Räkna sidorna

Namn: _____ Datum: _____

Räkna sidorna på varje figur. Skriv talet.

1

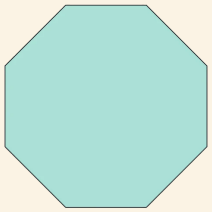

2

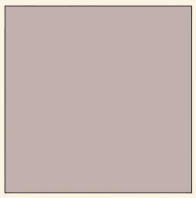

3

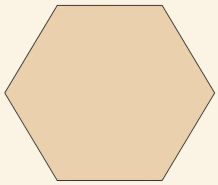

4

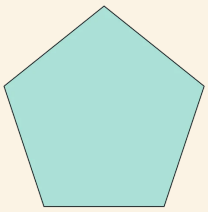

5

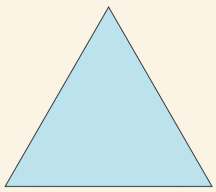

6

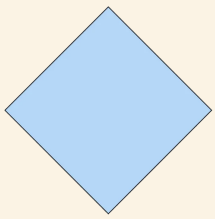