


Varmt eller kallt?

Namn: _____ Datum: _____


★ Läs varje termometer. Skriv temperaturen den visar.

1




A vertical thermometer with a scale from 0 to 40 in increments of 5. The red liquid level is at the 35 mark.

2



A vertical thermometer with a scale from 0 to 40 in increments of 5. The red liquid level is at the 5 mark.

3



A vertical thermometer with a scale from 0 to 40 in increments of 5. The red liquid level is at the 10 mark.