Kubtorn

Namn: _____ Datum: _____

Räkna alla kuber i varje torn. Skriv summan.

1

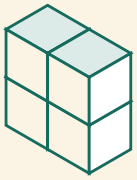

2

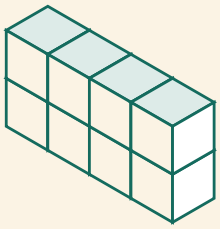

3

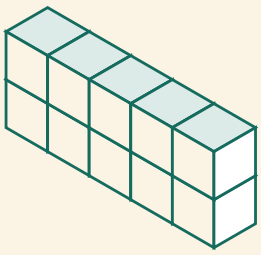

4

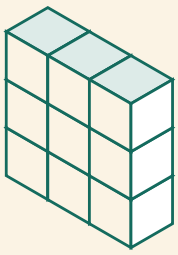