Faktorn som saknas

Namn: _____ Datum: _____

Titta på rutnätet. Skriv faktorn som saknas.

1

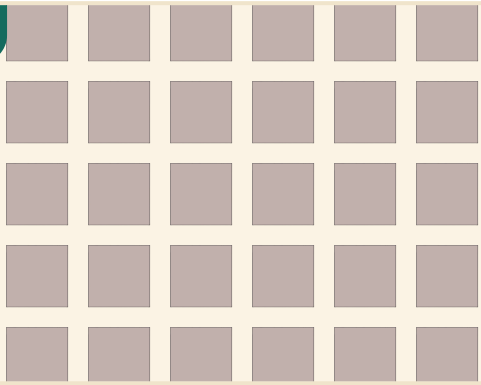

☐ × 6 = 30

2

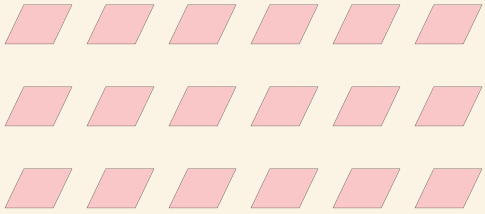

☐ × 6 = 18

3

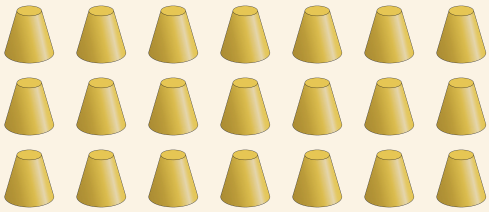

☐ × 7 = 21

4

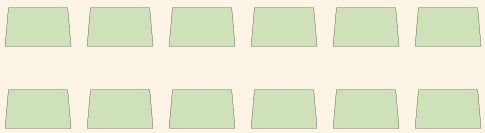

☐ × 6 = 12