Bildaddition

Namn: _____ Datum: _____

Räkna båda grupperna. Skriv hur många det är tillsammans.

1

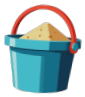

+

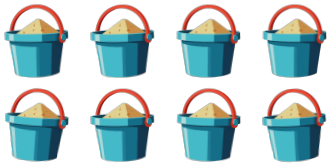

=

2

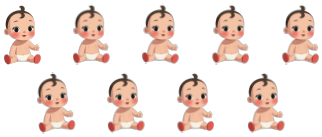

+

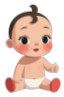

=

3

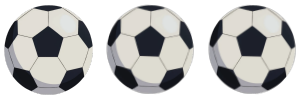

+

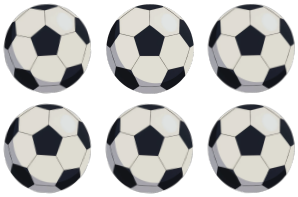

=

4

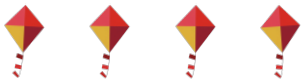

+

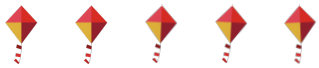

=