Skattjakt

Följ ledtrådarna och hitta skatten!

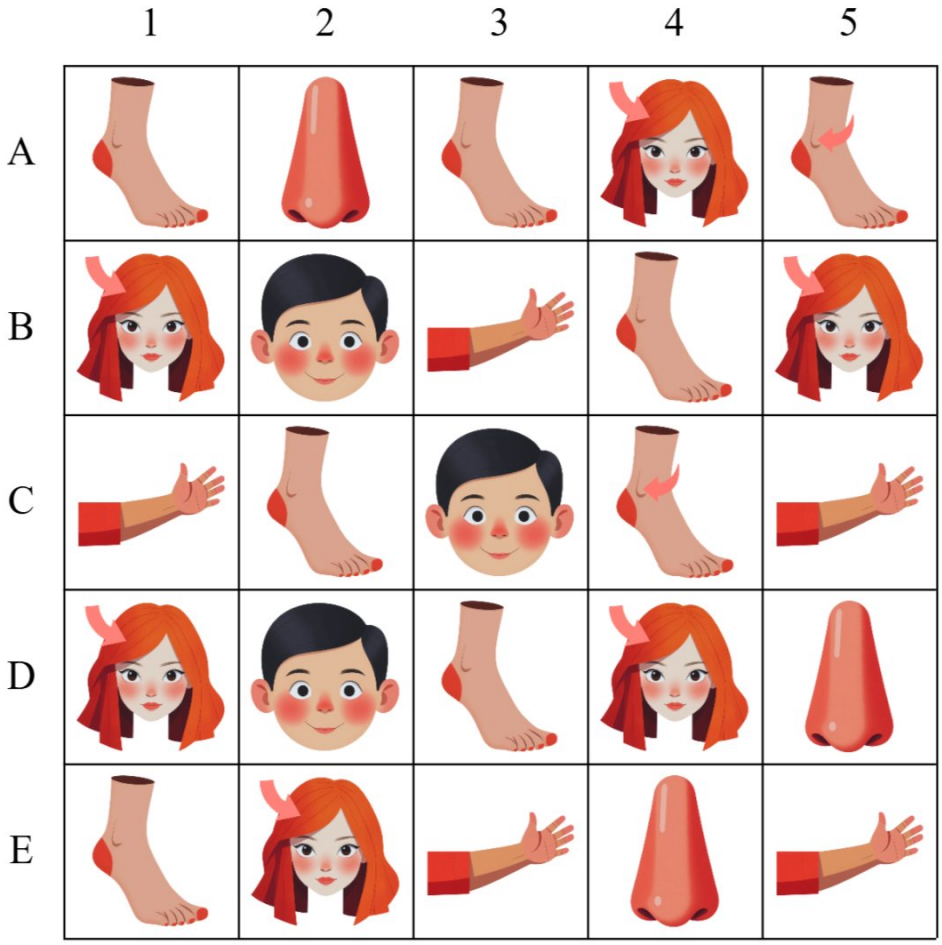

Börja vid E2.
Flytta åt höger 2 rutor.
Flytta åt vänster 2 rutor.
Flytta uppåt 3 rutor.
Flytta nedåt 2 rutor Var är skatten?

Made with LessonCraftStudio.com